O’clock – Draw the hands (words) 2

Name: **Date:**

- Draw the missing hands on each clock.

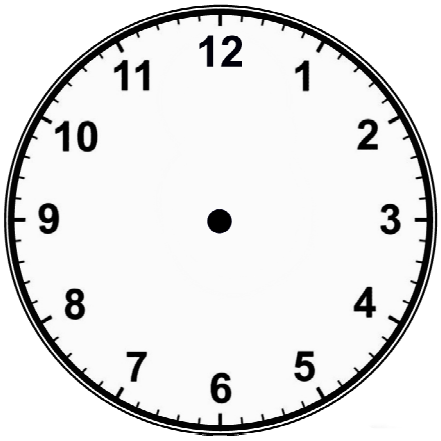	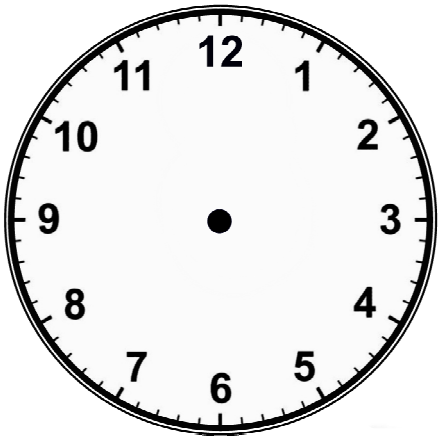	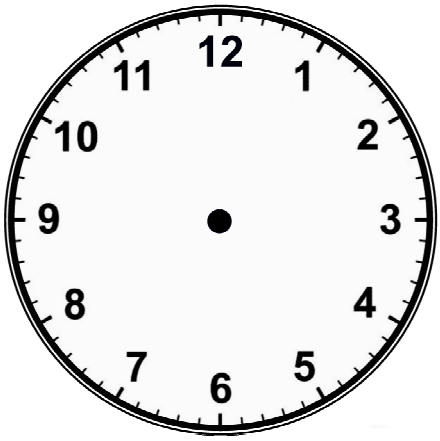
5 o’clock	10 o’clock	8 o’clock
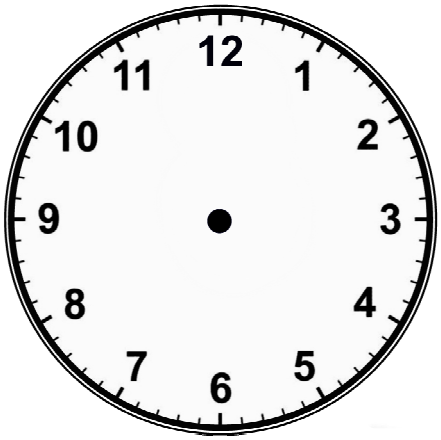	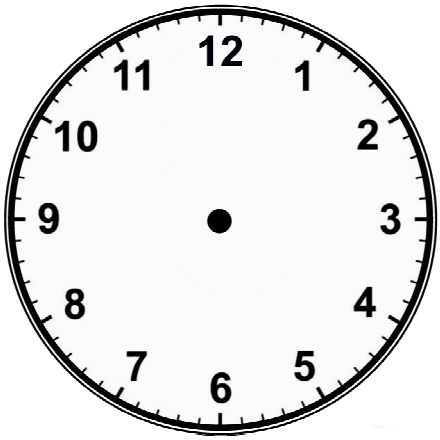	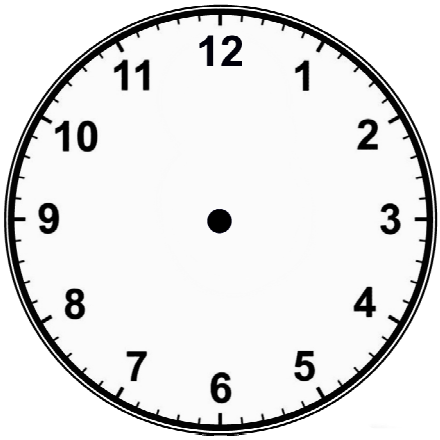
12 o’clock	1 o’clock	4 o’clock
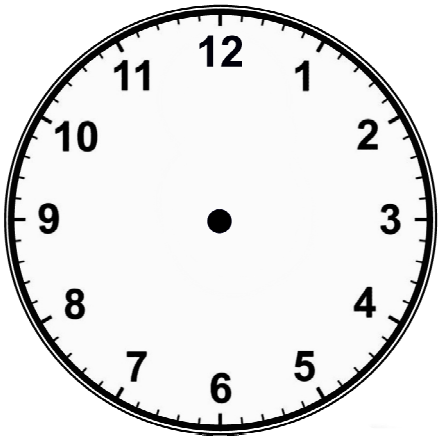	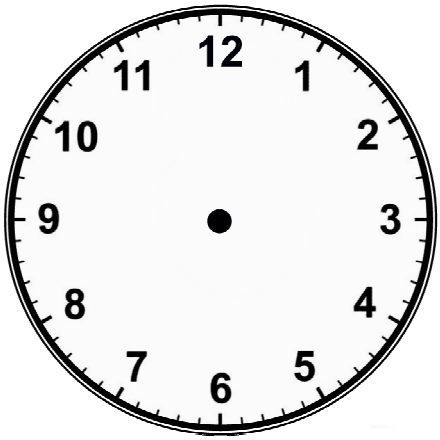	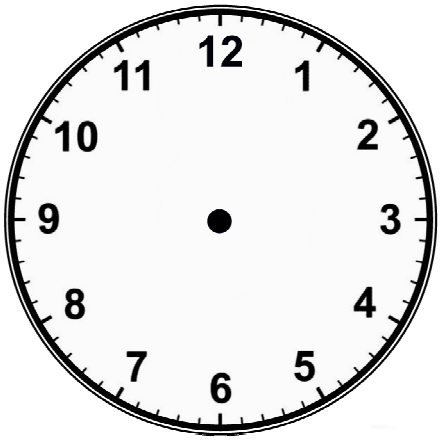
3 o’clock	6 o’clock	7 o’clock

© www.snappymaths.com For non-commercial, educational use only.