Train Timetable

Challenge Cards

Train Timetable

1.

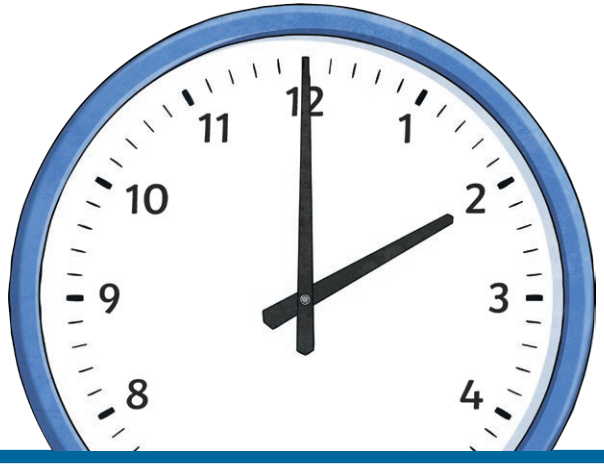

Journey B takes 1 hour 15 mins to get from London to Derby. What time do you arrive at Derby?

twinkl.com

Train Timetable

2.

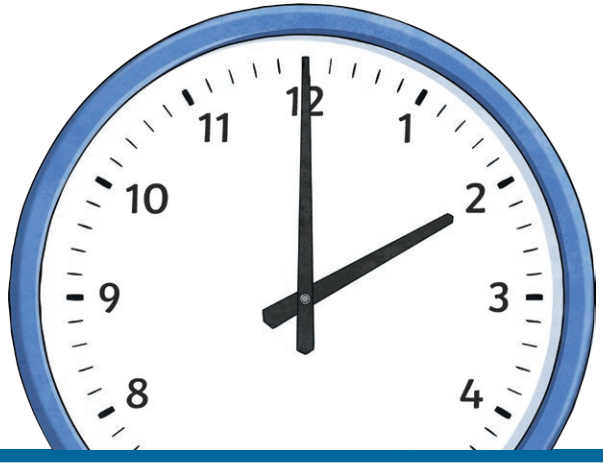

Journey C takes a total of 3 hours, what time does it arrive at Newcastle?

twinkl.com

Train Timetable

3.

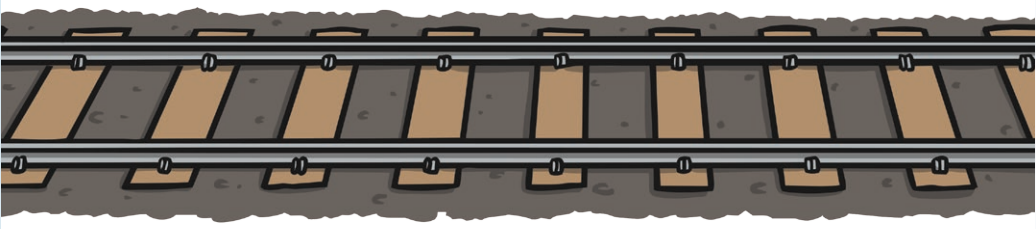

How long do journeys A and B take?

twinkl.com

Train Timetable

4.

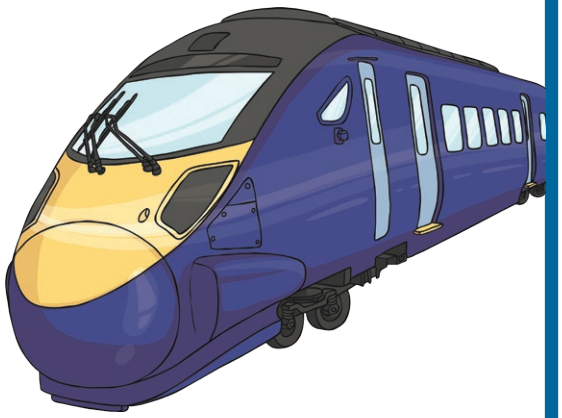

You need to be at Hull for 13:30, which is the best train to catch?

twinkl.com

Train Timetable

5.

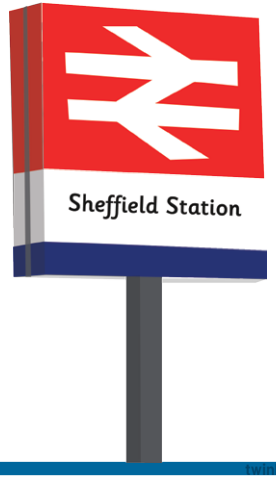

You get to Sheffield at 16:50. How long do you have to wait for a train to Newcastle?

twinkl.com

Train Timetable

6.

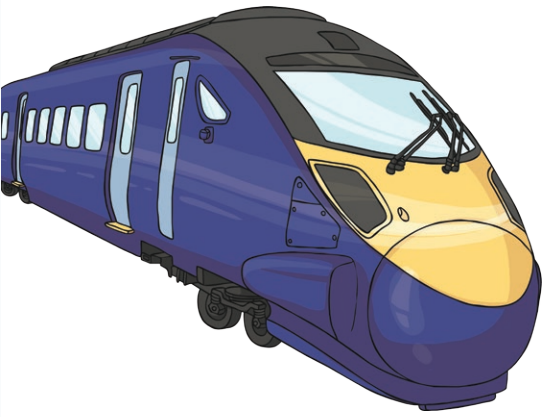

How many stations does the 11:30 train stop at before it reaches Hull?

twinkl.com