Primary Practice Questions

Corbettmaths

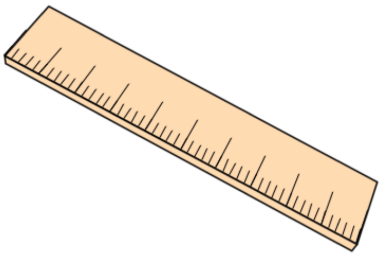

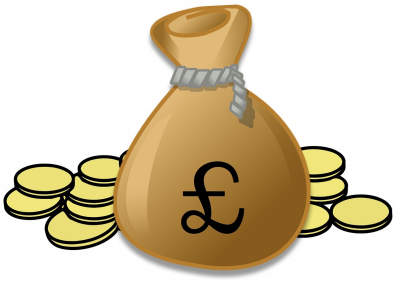

Fraction of Amounts

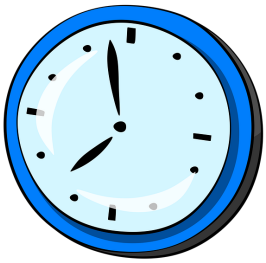

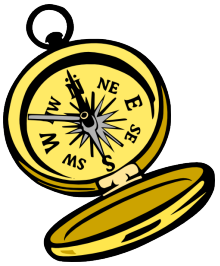

Tips

- Read each question carefully
- Attempt every question.
- Check your answers seem right.
- Always show your workings

Recap

Remember

- There are daily questions found at
  www.corbettmathsprimary.com/5-a-day/

© Corbettmaths 2018

1.

Work out $\frac{1}{4}$ of 24

2.

Work out $\frac{1}{3}$ of 18

3.

Work out $\frac{1}{5}$ of 60

© Corbettmaths 2018

4. Work out $\frac{2}{3}$ of 15

5. Work out $\frac{3}{4}$ of 36

6. Work out $\frac{2}{5}$ of 40

© Corbettmaths 2018

7. Work out $\frac{6}{7}$ of 56

8.

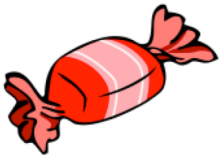

James has 20 sweets.

$\frac{3}{4}$ of the sweets are red.

How many sweets are red?

9. In a class, there are 27 children.

$\frac{2}{9}$ of the children wear glasses.

How many children **do not** wear glasses?

© Corbettmaths 2018

10. Raphael has a book with 120 page.

He has read $\frac{3}{5}$ of the pages in his book.

How many pages has Raphael read?

11.

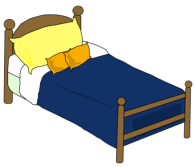

On Saturday, Victoria slept for $\frac{3}{8}$ of the day.

How many hours did Victoria sleep on Saturday?

© Corbettmaths 2018

12. Declan has £3,000

He puts $\frac{2}{5}$ of the money in the bank.

How much money did Declan put in the bank?

£

13.

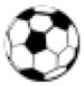

There are 1,526 fans at a football match.

$\frac{3}{7}$ of the fans are children.

How many children attended the football match?

© Corbettmaths 2018

14. Shane has saved £450

He spends $\frac{1}{5}$ of the £450 on a new tyre for his car.

He spends $\frac{2}{3}$ of the £450 on a new guitar.

How much money does Shane have left?

£

© Corbettmaths 2018